BrainPOP ADVANCED ACTIVITY

Name: .....

Date: .....

ACCELERATION

LABEL

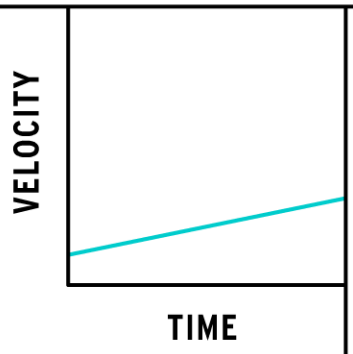

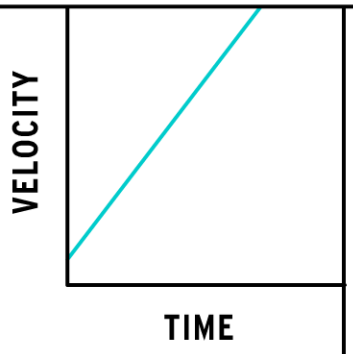

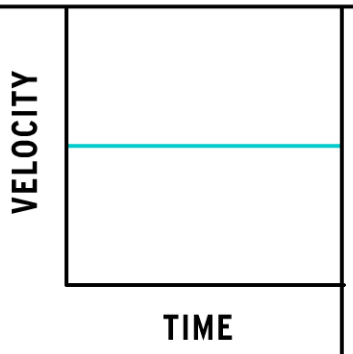

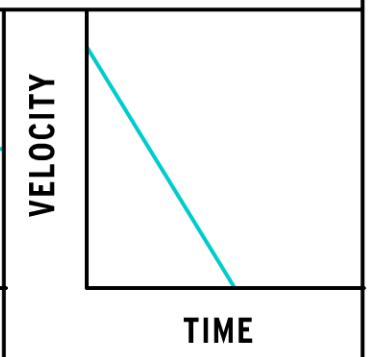

Using the word bank below, label the following acceleration graphs. Assume all velocity (m/s) and time (s) increments are the same for each graph.

ACCELERATION CONSANT FAST NEGATIVE POSITIVE SLOW VELOCITY ZERO

.....	.....	.....	.....
.....	.....	.....	.....
.....	.....	.....	.....
.....	.....	.....	.....
.....	.....	.....	.....
.....	.....	.....	.....

THINK ABOUT IT

What is negative acceleration? Give an example.

.....

.....

.....

.....

.....

1999-2018 BrainPOP. All rights reserved. Visit us at http://www.brainpop.com